UNIT-3

The Greedy Method: Introduction, Huffman Trees and codes, Minimum Coin Change problem, Knapsack problem, Job sequencing with deadlines, Minimum Cost Spanning Trees, Single Source Shortest paths.

Q) Define the following terms.

i. Feasible solution ii. Objective function iii. Optimal solution

Feasible Solution: Any subset that satisfies the given constraints is called feasible solution.

Objective Function: Any feasible solution needs either maximize or minimize a given function which is called objective function.

Optimal Solution: Any feasible solution that maximizes or minimizes the given objective function is called an optimal solution.

Q) Describe Greedy technique with an example.

Greedy method constructs a solution to an optimization problem piece by piece through a sequence of choices that are:

- feasible, i.e. satisfying the constraints.
- locally optimal, i.e., it has to be the best local choice among all feasible choices available on that step.
- irrevocable, i.e., once made, it cannot be changed on subsequent steps of the algorithm.

For some problems, it yields a globally optimal solution for every instance.

The following is the general greedy approach for control abstraction of subset paradigm.

```
Algorithm Greedy(a,n)
//a[1:n] contains n inputs
{
  solution := Φ // initializes to empty
  for i:=1 to n do
  {
    x := select(a);
    if Feasible(solution x) then
       solution := union(solution, x)
  }
  return solution;
}
```

Eg. Minimum Coin Change:

Given unlimited amounts of coins of denominations d1 > … > dm , give change for amount n with the least number of coins.

here, d1 = 25c, d2 =10c, d3 = 5c, d4 = 1c and n = 48c

Greedy approach: At each step we take a maximum denomination coin which is less than or equal to remaining amount required.

Step 1: 48 – 25 = 23
Step 2: 23 – 10 = 13
Step 3: 13 – 10 = 03
Step 4: 03 – 01 = 02
Step 5: 02 – 01 = 01
Step 6: 01 – 01 = 00

Solution: <1, 2, 0, 3> i.e; d1 – 1coin, d2 – 2 coins, d3 – 0 coin and d4 – 3 coins.

Greedy solution is optimal for any amount and "normal" set of denominations.

Q) Explain Huffman tree and Huffman code with suitable example.

Huffman tree is any binary tree with edges labeled with 0's and 1's yields a prefix-free code of characters assigned to its leaves.

Huffman coding or prefix coding is a lossless data compression algorithm. The idea is to assign variable-length codes to input characters, lengths of the assigned codes are based on the frequencies of corresponding characters.

Algorithm to build Huffman tree:

// Input is an array of unique characters along with their frequency of occurrences and output is Huffman Tree.

1. Create a leaf node for each unique character and build a min heap of all leaf nodes.
2. Extract two nodes with the minimum frequency from the min heap.
3. Create a new internal node with a frequency equal to the sum of the two nodes frequencies. Make the first extracted node as its left child and the other extracted node as its right child. Add this node to the min heap.
4. Repeat step2 and step3 until the heap contains only one node. The remaining node is the root node and the tree is complete.

Time complexity: O(nlogn) where n is the number of unique characters. If there are n nodes, extractMin() is called 2*(n – 1) times. extractMin() takes O(logn) time as it calles minHeapify(). So, overall complexity is O(nlogn).

Eg.

character	A	B	C	D	_
frequency	0.35	0.1	0.2	0.2	0.15

The code word for the character will be 001, 010, 011, 100 and 101 (fixed length encoding) without using Huffman coding, i.e; on an average we need 3 bits to represent a character.

Step1:

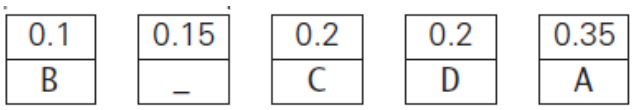

Step2:

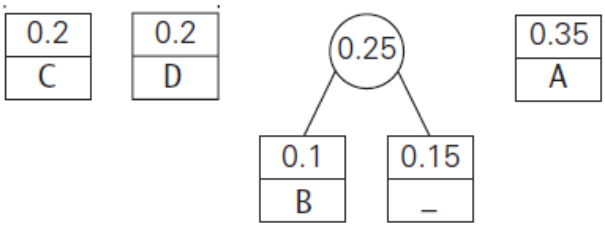

Step3:

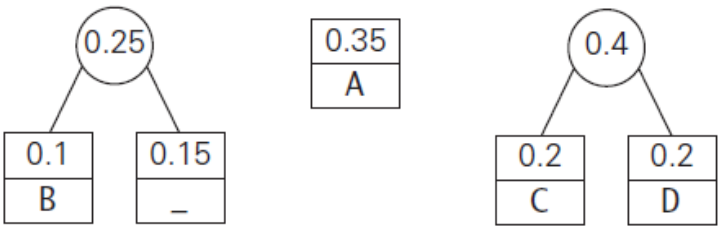

Step4:

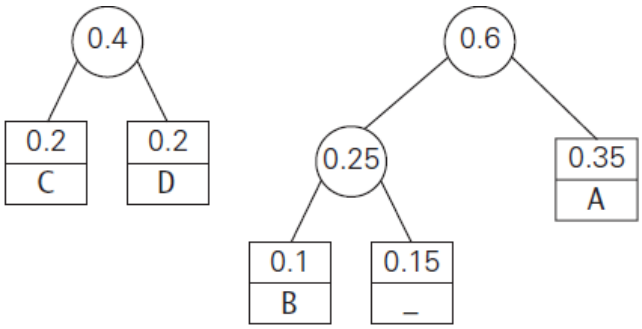

Step5:

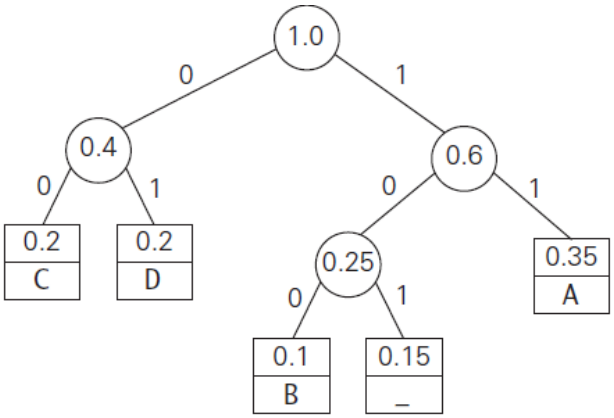

Therefore, the codeword we get after using Huffman coding is

character	A	B	C	D	_
frequency	0.35	0.1	0.2	0.2	0.15
codeword	11	100	00	01	101

Average bits per character using Huffman coding
= 2*0.35 + 3*0.1 + 2*0.2 + 2*0.2 + 3*0.15
= 2.25
Therefore, compression ratio: (3 - 2.25)/3*100% = 25%

Q) Briefly explain about knapsack problem with an example.

Knapsack Problem

Given a set of items, each with a weight and a value, determine a subset of items to include in a collection so that the total weight is less than or equal to a given limit and the total value is as large as possible.

Fractional Knapsack

In this case, items can be broken into smaller pieces, hence we can select fractions of items.

According to the problem statement,

- There are **n** items in the store
- Weight of $\mathbf{i^{th}}$ item wi > 0
- Profit for $\mathbf{i^{th}}$ item pi>0 and
- Capacity of the Knapsack is **W**

In this version of Knapsack problem, items can be broken into smaller pieces. So, the thief may take only a fraction $\boldsymbol{x_i}$ of $\mathbf{i^{th}}$ item.

$$0 \le xi \le 1$$

The $\mathbf{i^{th}}$ item contributes the weight xi *wi to the total weight in the knapsack and profit xi.pi to the total profit.

Hence, the objective of this algorithm is to

$$\text{Maximize } \sum_{n=1}^{n} xi.\,pi$$

subject to constraint,

$$\sum_{n=1}^{n} xi.\,wi \le W$$

It is clear that an optimal solution must fill the knapsack exactly, otherwise we could add a fraction of one of the remaining items and increase the overall profit.

Thus, an optimal solution can be obtained by

$$\sum_{n=1}^{n} xi.\,wi = W$$

Algorithm Greedyknapsack(m,n)

```
//p[1:n] and w[1:n] contain the prfits and weights respectively
//all n objects are ordered p[i]/w[i] ≥ p[i+1]/w[i+1]
//m is the knapsack size and x[1:n] is the solution vector
{
  for i:=1 to n do
    x[i]:=0.0;
  u := m;
  for i:=1 to n do
  {
    if(w[i] > u) then
      break;
    x[i] := 1;
    u := u - w[i];
  }
  if(i ≤ n) then
    x[i]:= u/w[i];
}
```

Analysis

If the provided items are already sorted into a decreasing order of p_i/w_i, then the while loop takes a time in ***O(n)***; Therefore, the total time including the sort is in ***O(n logn)***.

Eg. Let us consider that the capacity of the knapsack ***W* = 60** and the list of provided items are shown in the following table −

Item	A	B	C	D
Profit	280	100	120	120
Weight	40	10	20	24

Step 1: find p/w ratio for each item.

Item	A	B	C	D
Profit	280	100	120	120
Weight	40	10	20	24
Ratio p_i/w_i	7	10	6	5

Step2:

As the provided items are not sorted based on p_i/w_i. After sorting, the items are as shown in the following table.

Item	B	A	C	D
Profit	100	280	120	120
Weight	10	40	20	24
Ratio p_i/w_i	10	7	6	5

Step3:

We choose 1st item B as weight of ***B*** is less than the capacity of the knapsack.

Now knapsack contains weight = 60 – 10 = 50

Step4:

item ***A*** is chosen, as the available capacity of the knapsack is greater than the weight of ***A***.

Now knapsack contains weight = 50 – 40 = 10

Step5:

Now, ***C*** is chosen as the next item. However, the whole item cannot be chosen as the remaining capacity of the knapsack is less than the weight of ***C***.

Hence, fraction of ***C*** (i.e. (60 − 50)/20) is chosen.

Now, the capacity of the Knapsack is equal to the selected items. Hence, no more item can be selected.

The total weight of the selected items is **10 + 40 + 20 * (10/20) = 60**

And the total profit is **100 + 280 + 120 * (10/20) = 380 + 60 = 440**

Eg 2. Find an optimal solution to the Knapsack instance $n=7$, $m=18$, $(P_1, P_2, \ldots P_7) = (15, 5, 6, 7, 16, 0, 1)$ & $(w_1, w_2, \ldots w_7) = (7, 4, 8, 2, 1, 4, 1)$

Given knapsack instance is

$n = 7$ (no. of items), $m = 18$ (capacity of Knapsack)

Profits $(P1, P2, \ldots P_7) = (15, 5, 6, 7, 16, 0, 1)$

Weights $(w1, w2, \ldots w_7) = (7, 4, 8, 2, 1, 4, 1)$

Let us find P_i/w_i for the items

Item, I	I1	I2	I3	I4	I5	I6	I7
Profit, P	15	5	6	7	16	0	1
Weight, w	7	4	8	2	1	4	1
P_i/w_i	2.14	1.25	0.75	3.5	16	0	1

After arranging the given items in non-decreasing order of P_i/w_i, we have

I	I5	I4	I1	I2	I7	I3	I6
P	16	7	15	5	1	6	0
w	1	2	7	4	1	8	4

The way of filling the knapsack with the given items is as shown below

3/8 (I3)	m=0
I7	m=3
I2	m=4
I1	m=8
I4	m=15
I5	m=18-1=17
—	m=18

$\therefore$ Solution is

$(x1, x2, \ldots x_7) = (1, 1, 3/8, 1, 1, 0, 1)$

$$\text{Profit} = \sum_{i=1}^{7} P_i x_i$$

$$= 15(1) + 5(1) + 6(3/8) + 7(1) + 16(1) + 0(0) + 1(1)$$

$$= 46.25$$

Q) Explain job sequencing with deadlines indetail with an example.

We are given a set of n jobs. Associated with job i is an integer deadline di ≥ 0 and a profit $p_i>0$. For any job i, the profit p_i is earned iff the job is completed by its deadline.

To complete a job one has to process the job on a machine for one unit of time. Only one machine is available for processing jobs.

A feasible solution for this problem is a subset J of jobs such that each job in this subset can be completed by its deadline.

The value of a feasible solution J is the sum of the profits of the jobs in J. i.e; is $\sum_{i=J} Pi$

An optimal solution is a feasible solution with maximum value.

Eg.

Let $n = 4$, $(p_1, p_2, p_3, p_4) = (100, 10, 15, 27)$ and $(d_1, d_2, d_3, d_4) = (2, 1, 2, 1)$. The feasible solutions and their values are:

	feasible solution	processing sequence	value
1.	(1, 2)	2, 1	110
2.	(1, 3)	1, 3 or 3, 1	115
3.	(1, 4)	4, 1	127
4.	(2, 3)	2, 3	25
5.	(3, 4)	4, 3	42
6.	(1)	1	100
7.	(2)	2	10
8.	(3)	3	15
9.	(4)	4	27

The above is exhaustive technique in which we check all 1 and 2 jobs feasible possibilities and the optimal is 3rd sequence which is 4,1 sequence.

The following algorithm is a high level description of job sequencing:

```
Algorithm GreedyJob(d, J, n)
// J is a set of jobs that can be completed by their deadlines.
{
    J := {1};
    for i := 2 to n do
    {
        if (all jobs in J ∪ {i} can be completed
            by their deadlines) then J := J ∪ {i};
    }
}
```

The following JS is the correct implementation of above algorithm:

```
Algorithm JS(d, j, n)
// d[i] ≥ 1, 1 ≤ i ≤ n are the deadlines, n ≥ 1. The jobs
// are ordered such that p[1] ≥ p[2] ≥ ··· ≥ p[n]. J[i]
// is the ith job in the optimal solution, 1 ≤ i ≤ k.
// Also, at termination d[J[i]] ≤ d[J[i + 1]], 1 ≤ i < k.
{
    d[0] := J[0] := 0; // Initialize.
    J[1] := 1; // Include job 1.
    k := 1;
    for i := 2 to n do
    {
        // Consider jobs in nonincreasing order of p[i]. Find
        // position for i and check feasibility of insertion.
        r := k;
        while ((d[J[r]] > d[i]) and (d[J[r]] ≠ r)) do r := r − 1;
        if ((d[J[r]] ≤ d[i]) and (d[i] > r)) then
        {
            // Insert i into J[ ].
            for q := k to (r + 1) step −1 do J[q + 1] := J[q];
            J[r + 1] := i; k := k + 1;
        }
    }
    return k;
}
```

The above algorithm assumes that the jobs are already sorted such that P1 ≥ p2 ≥ ... ≥ pn. Further it assumes that n>=1 and the deadline d[i] of job i is atleast 1.

For the above algorithm JS there are 2 possible parameters in terms of which its time complexity can be measured.
1. the number of jobs, n
2. the number of jobs included in the solution J, which is s.

The while loop in the above algorithm is iterated atmost k times. Each iteration takes O(1) time.
The body of the conditional operator if require O(k-r) time to insert a job i.
Hence the total time for each iteration of the for loop is O(k). This loop is iterated for n-1 times.

If s is the final value of k, that is, S is the number of jobs in the final solution, then the total time needed by the algorithm is O(sn). Since s ≤ n, in worst case, the time complexity is $O(n^2)$

Eg. 1 Find an optimal solution using greedy method to the following instance of job sequencing with deadlines & profits problem.

$n = 7$, $(P_1, P_2, \cdots P_7) = (3, 5, 20, 18, 1, 6, 30)$ and

$(d_1, d_2, \cdots d_7) = (1, 3, 4, 3, 2, 1, 2)$

Given instance of job sequencing with deadlines & profits is

$n = 7$, $(P_1, P_2, \cdots P_7) = (3, 5, 20, 8, 1, 6, 30)$

$(d_1, d_2, \cdots d_7) = (1, 3, 4, 3, 2, 1, 2)$

After arranging the jobs in non-increasing order of profits

Jobs (J)	J7	J3	J4	J6	J2	J1	J5
Profits (P)	30	20	18	6	5	3	1
Deadlines (d)	2	4	3	1	3	1	2

- Initially we start with $J = \phi$ & profit value $\sum_{i \in J} P_i = 0$.
- we consider jobs in the above non-inc. order of Profits
- we add job, i to solution J if $J \cup \{i\}$ is feasible otherwise discard it.

S.No.	Job considered	Action taken	Feasible solution	Processing Sequence	Profit value
1.	–	–	$J = \{\phi\}$	–	0
2.	7	added to J slot = (1-2)	$J = \{7\}$	7	30
3.	3	added to J slot = (3-4)	$J = \{3, 7\}$	7, 3	30+20 = 50
4.	4	added to J slot = (2-3)	$J = \{3, 4, 7\}$	7, 4, 3	50+18 = 68
5.	6	added to J slot = (0-1)	$J = \{3, 4, 6, 7\}$	6, 7, 4, 3	68+6 = 74
6	2	discarded	$J = \{3, 4, 6, 7\}$	6, 7, 4, 3	74
7	1	discarded	$J = \{3, 4, 6, 7\}$	6, 7, 4, 3	74
8	5	discarded	$J = \{3, 4, 6, 7\}$	6, 7, 4, 3	74

$\therefore$ Job Sequence is $J = \{6, 7, 4, 3\}$ with Profit = 74.

Q) What is minimum spanning tree?
i) Explain Prim's algorithm with an example.
ii) Explain Kruskal's algorithm with an example.

A **spanning tree** of an undirected connected graph is its connected acyclic subgraph (i.e., a tree) that contains all the vertices of the graph. If such a graph has weights assigned to its edges,

A **minimum spanning tree** is its spanning tree of the smallest weight, where the weight of a tree is defined as the sum of the weights on all its edges.

The **minimum spanning tree problem** is the problem of finding a minimum spanning tree for a given weighted connected graph.

Eg.

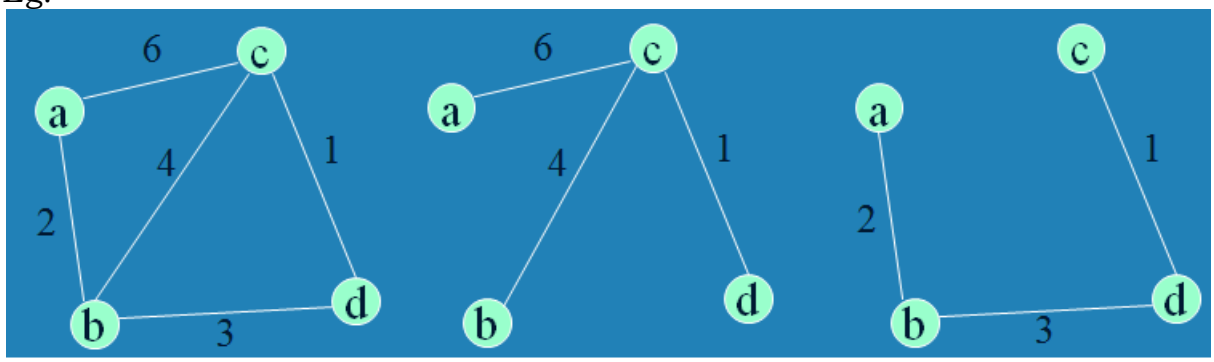

(a) (b) (c)

In the above image (a) is given graph and (b),(c) are two different spanning trees. Image (c) is the minimum spanning tree as it have less cost compare to (b).

i. Prim's algorithm:

- Start with tree T_1 consisting of one (any) vertex and "grow" tree one vertex at a time to produce MST through a series of expanding subtrees $T_1, T_2, \ldots, T_n$
- On each iteration, construct T_{i+1} from T_i by adding vertex not in T_i that is closest to those already in T_i (this is a "greedy" step!)
- Stop when all vertices are included.

ALGORITHM *Prim(G)*

```
//Prim's algorithm for constructing a minimum spanning tree
//Input: A weighted connected graph G = ⟨V, E⟩
//Output: E_T, the set of edges composing a minimum spanning tree of G
V_T ← {v_0}   //the set of tree vertices can be initialized with any vertex
E_T ← ∅
for i ← 1 to |V| − 1 do
    find a minimum-weight edge e* = (v*, u*) among all the edges (v, u)
    such that v is in V_T and u is in V − V_T
    V_T ← V_T ∪ {u*}
    E_T ← E_T ∪ {e*}
return E_T
```

- Needs priority queue for locating closest fringe(not visited) vertex.
- Efficiency:
  i. $O(n^2)$ for weight matrix representation of graph and array implementation of priority queue
  ii. O(m log n) for adjacency lists representation of graph with n vertices and m edges and min-heap implementation of the priority queue

Eg.

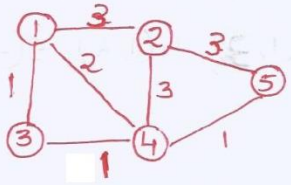

Eg 1: Find Minimum spanning tree for the below graph using Prim's alg with starting vertex = {1}

(i)

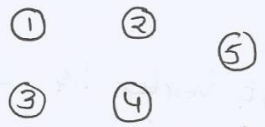

$V_T = \{1\}$, $E_T = \{\phi\}$ & MST at this instance is as follows

Remaining vertices are : 2(1,3), 3(1,1), 4(1,2), 5(−,∞)

vertex Parent cost from Parent to vertex

(ii)

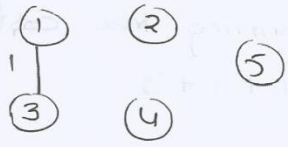

From remaining vertices min. cost vertex is 3(1,1).

∴ add vertex 3 to $V_T \Rightarrow V_T = \{1, 3\}$ and

$E_T = \{(1,3)\}$

Now, considering $V_T = \{1,3\}$ the remaining vertices are : 2(1,3), 4(1,2), 5(−,∞), 4(3,1)

is add as 4 is not in V_T

Now at this instance, MST is

(iii)

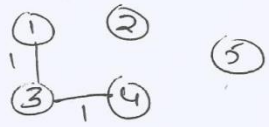

From remaining vertices min. cost vertex is 4(3,1).

∴ add vertex 4 to $V_T \Rightarrow V_T = \{1, 3, 4\}$ &

$E_T = \{(1,3), (3,4)\}$

Now, considering $V_T = \{1,3,4\}$, the remaining vertices are : 2(1,3), 4(1,2), 5(−,∞), 2(4,3), 5(4,1)

added as 2,5 not in V_T

(iv)

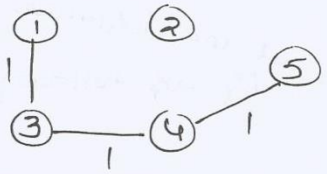

From remaining vertices min. cost vertex is 5(4,1)

$\therefore V_T = \{1, 3, 4, 5\}$ & $E_T = \{(1,3), (3,4), (4,5)\}$

Now, remaining vertices are: 2(1,3), 4(1,2), 5(-,∞) 2(4,3), 2(5,3).

(v) From remaining vertices min. cost vertex is 4(1,2).

But vertex 4 is already in V_T. So reject it.

Now, remaining vertices: 2(1,3), 5(-,∞), 2(4,3) & 2(5,3)

(vi)

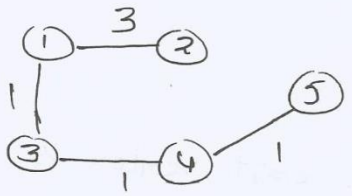

From remaining vertices min. cost vertex is 2(1,3)

$\therefore V_T = \{1, 3, 4, 5, 2\}$ & $E_T = \{(1,3), (3,4), (4,5), (1,2)\}$

as we reach (n-1) edges we stop iterating

Now, min. spaning tree is

Min. spanning tree cost is

$= 1 + 1 + 1 + 3$

$= 6.$

Eg. 2:

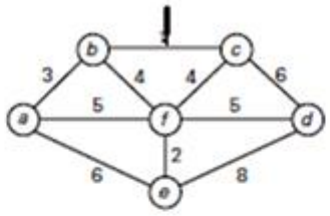

Tree vertices	Remaining vertices	Illustration
a(−, −)	**b(a, 3)** c(−, ∞) d(−, ∞) e(a, 6) f(a, 5)	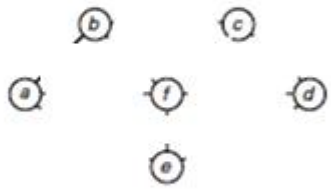
b(a, 3)	**c(b, 1)** d(−, ∞) e(a, 6) f(b, 4)	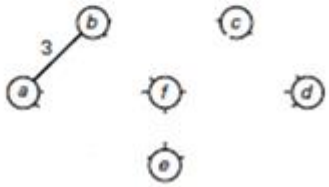
c(b, 1)	d(c, 6) e(a, 6) **f(b, 4)**	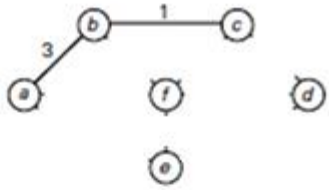
f(b, 4)	d(f, 5) **e(f, 2)**	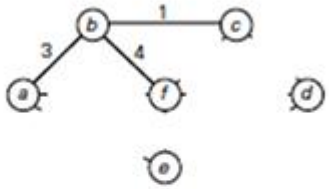
e(f, 2)	**d(f, 5)**	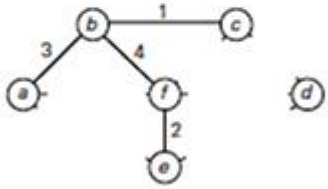
d(f, 5)		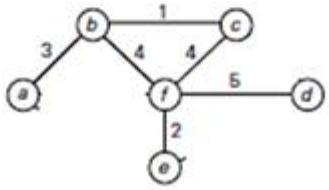

ii.

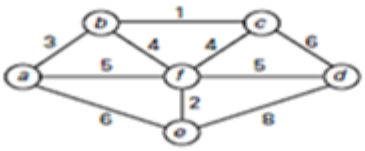

Kruskal's algorithm:

- Sort the edges in nondecreasing order of lengths
- "Grow" tree one edge at a time to produce MST through a series of expanding forests $F_1, F_2, \ldots, F_{n-1}$
- On each iteration, add the next edge on the sorted list unless this would create a cycle. (If it would, skip the edge.)

ALGORITHM *Kruskal(G)*

//Kruskal's algorithm for constructing a minimum spanning tree
//Input: A weighted connected graph $G = \langle V, E \rangle$
//Output: E_T, the set of edges composing a minimum spanning tree of G
sort E in nondecreasing order of the edge weights $w(e_{i_1}) \leq \cdots \leq w(e_{i_{|E|}})$
$E_T \leftarrow \varnothing$; $ecounter \leftarrow 0$ //initialize the set of tree edges and its size
$k \leftarrow 0$ //initialize the number of processed edges
while $ecounter < |V| - 1$ **do**
  $k \leftarrow k + 1$
  if $E_T \cup \{e_{i_k}\}$ is acyclic
    $E_T \leftarrow E_T \cup \{e_{i_k}\}$; $ecounter \leftarrow ecounter + 1$
return E_T

- Algorithm looks easier than Prim's but is harder to implement (checking for cycles!)
- Cycle checking: a cycle is created iff added edge connects vertices in the same connected component
- Runs in *O(m log m)* time, with $m = |E|$. The time is mostly spent on sorting.

Tree edges	Sorted list of edges	Illustration
—	bc 1, cf 2, ab 3, bf 4, cf 4, af 5, df 5, ae 6, cd 6, de 8	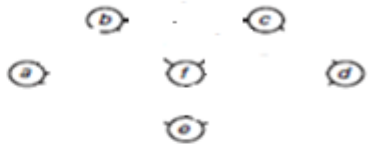
bc 1	bc 1, cf 2, ab 3, bf 4, cf 4, af 5, df 5, ae 6, cd 6, de 8	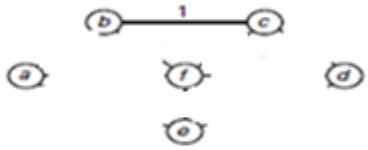
cf 2	bc 1, cf 2, ab 3, bf 4, cf 4, af 5, df 5, ae 6, cd 6, de 8	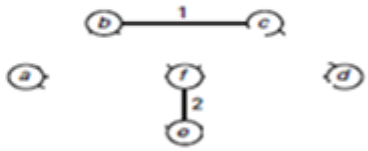
ab 3	bc 1, cf 2, ab 3, bf 4, cf 4, af 5, df 5, ae 6, cd 6, de 8 cf & af are rejected	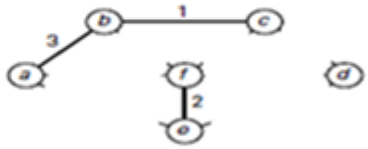
bf 4	bc 1, cf 2, ab 3, bf 4, cf 4, af 5, df 5, ae 6, cd 6, de 8	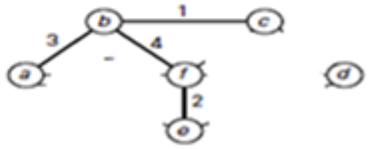
df 5		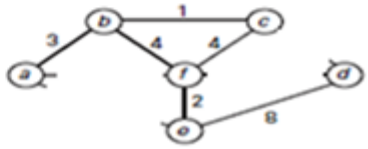

Q) Explain indetail about single source shortest path problem.

Single Source Shortest Paths Problem: Given a weighted connected (directed) graph G, find shortest paths from source vertex s to each of the other vertices.

Dijkstra's algorithm: Similar to Prim's MST algorithm, with a different way of computing numerical labels: Among vertices not already in the tree, it finds vertex u with the smallest sum

$$\mathbf{d_v + w(v,u)}$$

where

v is a vertex for which shortest path has been already found on preceding iterations (such vertices form a tree rooted at s)

d_v is the length of the shortest path from source s to v

w(v,u) is the length (weight) of edge from v to u.

ALGORITHM *Dijkstra(G, s)*

```
//Dijkstra's algorithm for single-source shortest paths
//Input: A weighted connected graph G = ⟨V, E⟩ with nonnegative weights
//       and its vertex s
//Output: The length d_v of a shortest path from s to v
//        and its penultimate vertex p_v for every vertex v in V
Initialize(Q)   //initialize priority queue to empty
for every vertex v in V
    d_v ← ∞;   p_v ← null
    Insert(Q, v, d_v)   //initialize vertex priority in the priority queue
d_s ← 0;   Decrease(Q, s, d_s)   //update priority of s with d_s
V_T ← ∅
for i ← 0 to |V| − 1 do
    u* ← DeleteMin(Q)   //delete the minimum priority element
    V_T ← V_T ∪ {u*}
    for every vertex u in V − V_T that is adjacent to u* do
        if d_u* + w(u*, u) < d_u
            d_u ← d_u* + w(u*, u);   p_u ← u*
            Decrease(Q, u, d_u)
```

- Doesn't work for graphs with negative weights
- Applicable to both undirected and directed graphs
- Efficiency
  - $O(|V|^2)$ for graphs represented by weight matrix and array implementation of priority queue
  - $O(|E|\log|V|)$ for graphs represented by adj. lists and min-heap implementation of priority queue

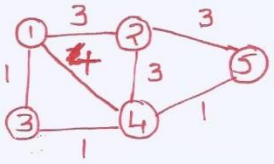

Eg 1. Find the shortest path from vertex 1 to remaining vertices in the following graph

(i)

Vertex (V)	1	2	3	4	5
dist. (d)	∞	∞	∞	∞	∞
Parent (P)	-1	-1	-1	-1	-1

(ii) Starting vertex is 1 $\Rightarrow$

Vertex V	1	2	3	4	5
dist. (d)	0	∞	∞	∞	∞
Parent (P)	0*	-1	-1	-1	-1

$V_T = \{\phi\}$

(iii) $U =$ min. distance vertex $= 1$

$V_T = \{1\}$

adjacent vertices of $1 = \{2, 3, 4\}$

(a) adjacent vertex, $v = 2$:

The constraint to update d_v & P_v is

$$d_u + w(u, v) < d_v$$

$$= d_1 + w(1, 2) < d_2$$

$$= 0 + 3 < \infty, \text{ is True}$$

$\therefore$ update $d[2] = 0 + 3 = 3$ & $P[2] = U = 1$.

(b) $v = 3$.

$$d_1 + w(1, 3) < d_3 = 0 + 1 < \infty, \text{ is True}$$

$\therefore$ $d[3] = 1$ & $P[3] = 1$

(c) $v = 4$. $d_1 + w(1, 4) < d_4 = 0 + 4 < \infty$, is True

$\therefore$ $d[4] = 4$, $P[4] = 1$.

V	1	2	3	4	5
d	0	3	1	4	∞
P	0	1	1	1	-1

(iv) $u = 3$ ($\because$ Vertex 3 not in V_T after vertex 1)

$V_T = \{1, 3\}$

$V_i = \{1, 4\}$

$v = 1 \Rightarrow$ 1 is in V_T, don't consider

$v = 4 \Rightarrow d_3 + w(3,4) < d_4 = 1 + 1 < 4$ True

$\therefore$ update of $d[4] = 2$ $P[4] = 3$

V	1	2	3	4	5
d	0	3	1	2	∞
P	0	1	1	3	-1

(v) $u = 4 \Rightarrow V_T = \{1, 3, 4\}$

$V_i = \{1, 2, 3, 5\}$

$v = 1 \Rightarrow$ not considered as 1 in V_T

Similarly $v = 3$ also not considered

$v = 2 \Rightarrow d_4 + w(4,2) < d_2 = 2 + 3 < 3$, not True

$\therefore$ No update of $d[2]$ & $P[2]$.

$v = 5 \Rightarrow d_4 + w(4,5) < d_5 = 2 + 1 < \infty$, True

$\therefore$ update $d[5] = 3$, $P[5] = 4$.

V	1	2	3	4	5
d	0	3	1	2	3
P	0	1	1	3	4

(vi) $u = 2 \Rightarrow V_T = \{1, 3, 4, 2\}$

$V_i = \{1, 4, 5\}$

$v = 1$ & 4 not considered as they are in V_T

$\therefore v = 5 \Rightarrow d_2 + w(2,5) < d_5 = 3 + 3 < 3$, not True

$\therefore$ No update of $d[5] \leftarrow p[5]$.

v	1	2	3	4	5
d	0	3	1	2	3
p	0	1	1	3	4

(vii) $u = 5 \Rightarrow V_T = \{1, 3, 4, 2, 5\}$

$V_i = \{2, 4\}$

$v = 2, 4$ not considered as they are in V_T.

v	1	2	3	4	5
d	0	3	1	2	3
p	0	1	1	3	4

$\therefore$ shortest paths are:

1-2 : 1 — 2, length = 3

1-3 : 1 — 3, length = 1

1-4 : 1 — 3 — 4, cost = 2

1-5 : 1 — 3 — 4 — 5, cost = 3.

Eg 2.

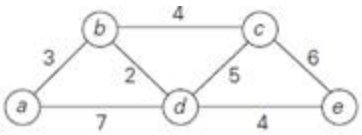

Tree vertices	Remaining vertices	Illustration
a(–, 0)	**b(a, 3)** c(–, ∞) d(a, 7) e(–, ∞)	
b(a, 3)	c(b, 3 + 4) **d(b, 3 + 2)** e(–, ∞)	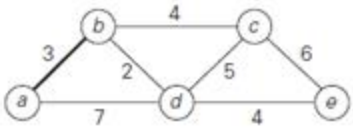
d(b, 5)	**c(b, 7)** e(d, 5 + 4)	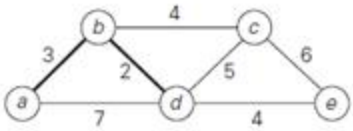
c(b, 7)	**e(d, 9)**	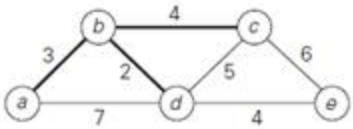
e(d, 9)		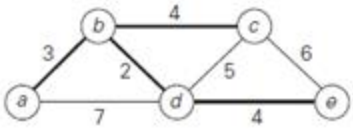

The shortest paths and their lengths are:
From a to b: a – b of length 3
From a to d: a – b – d of length 5
From a to c: a – b – c of length 7
From a to e: a – b – d – e of length 9